Fruity Fun with Algebra – Multiplication and Division

Solve the equations below by finding the correct value of the picture.
Tick the correct answer.

1. 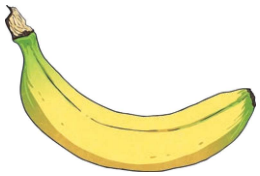 x 8 = 72 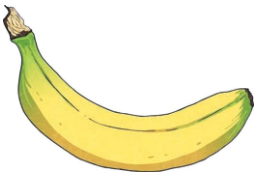

= 8 ☐
= 7 ☐
= 9 ☐

2. 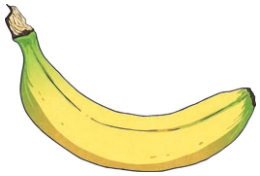 x 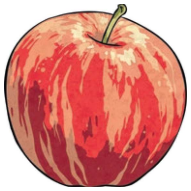 = 54 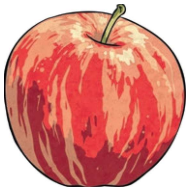

= 6 ☐
= 5 ☐
= 4 ☐

3. 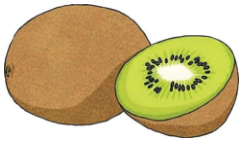 ÷ 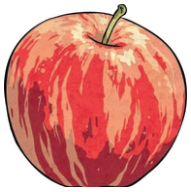 = 4 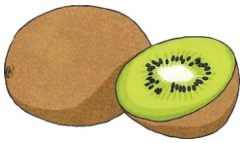

= 30 ☐
= 24 ☐
= 4 ☐

4. 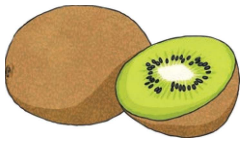 ÷ 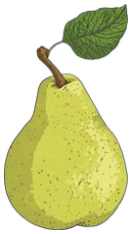 = 3 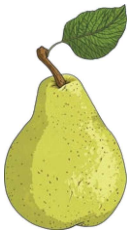

= 10 ☐
= 8 ☐
= 4 ☐

5. 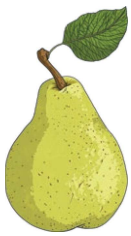 x 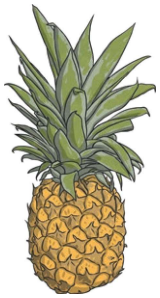 = 48 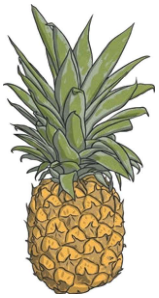

= 6 ☐
= 8 ☐
= 7 ☐

6. 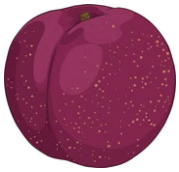 x 7 = 49 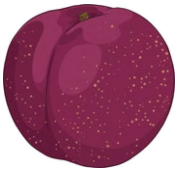

= 8 ☐

= 9 ☐

= 7 ☐

7. 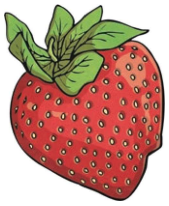 ÷ 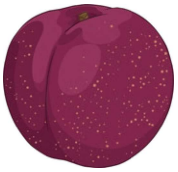 = 8 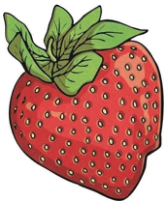

= 56 ☐

= 46 ☐

= 54 ☐

8. 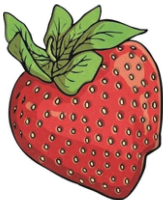 ÷ 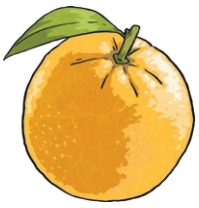 = 4 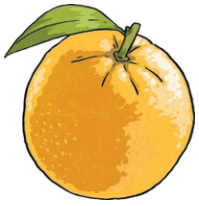

= 10 ☐

= 12 ☐

= 14 ☐

9. 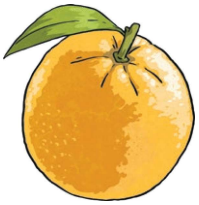 x 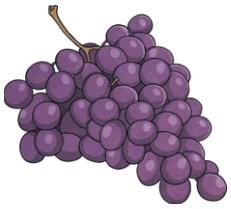 = 42 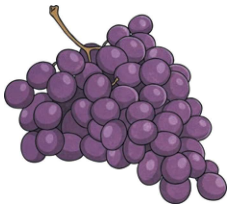

= 4 ☐

= 3 ☐

= 2 ☐

10. 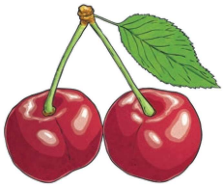 ÷ 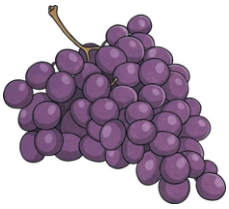 = 6 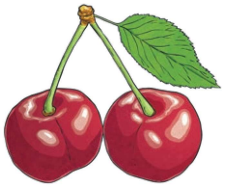

= 21 ☐

= 18 ☐

= 19 ☐